Name_____ Date _____

Adding

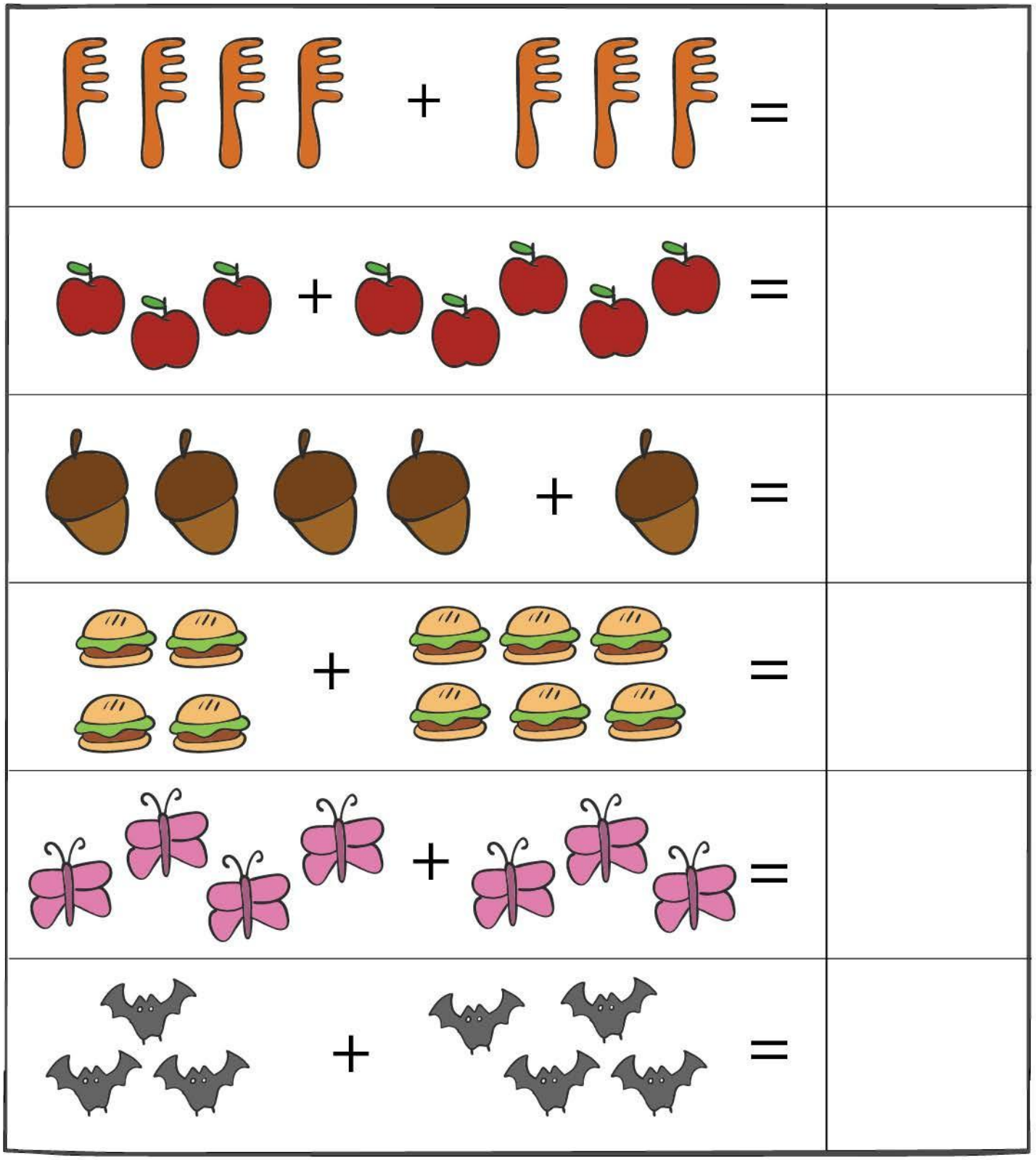

Count the two sets of objects on each line.
Write the sum (total number of objects)in the box.